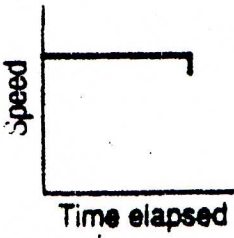


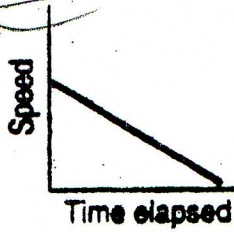
Indicate which graph matches the statement.

1. A train pulls into a station and lets off its passengers.

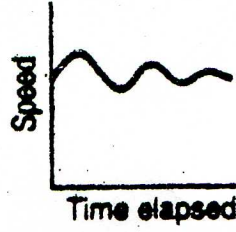
a)



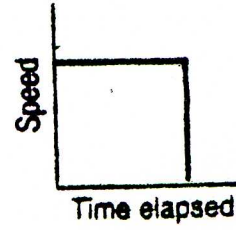
b)



c)

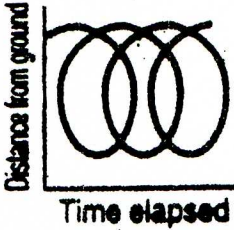


d)

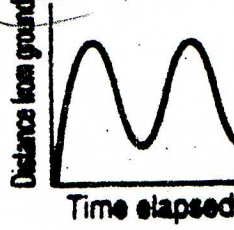


2. A man takes a ride on a ferris wheel.

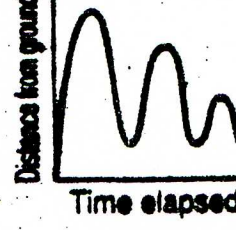
a)




b)



c)

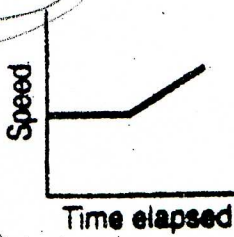


d)

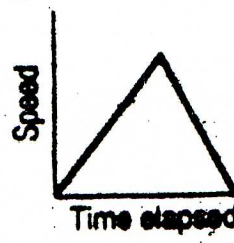


3. A woman climbs a hill at a steady pace and then starts to run down one side.

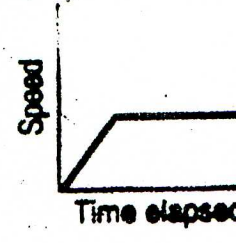
a)



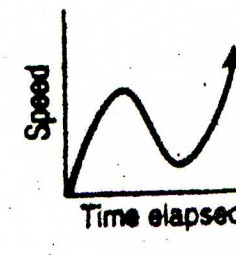
b)



c)

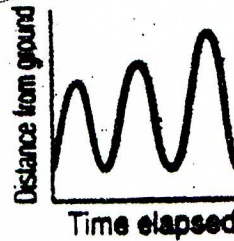


d)




4. A child swings on a swing.

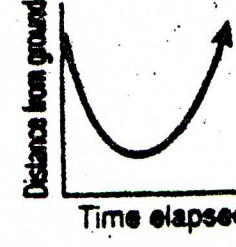
a)



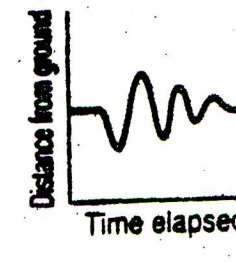
b)



c)

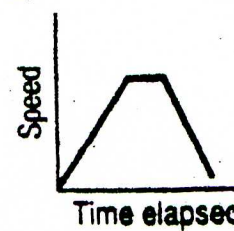


d)

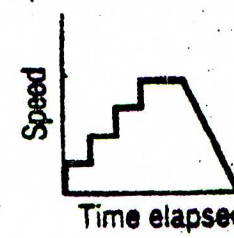


5. A child climbs up a slide and then slides down.

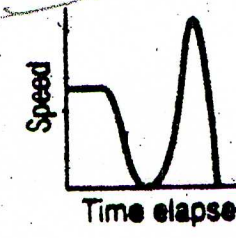
a)



b)



c)



d)

